SAINT JOHN'S ACADEMY, ALLAHABAD

CLASS II SEC. _____ SUMMER HOLIDAY HOMEWORK 2025-26

Name : _____ Adm Code. _____

[Note : The summer holiday homework is to be done on these sheets only and submitted to the Class teacher on the first day when the School reopens.]
Children must revise the portion taught from April to May 2025

ENGLISH LANGUAGE

Q.1)

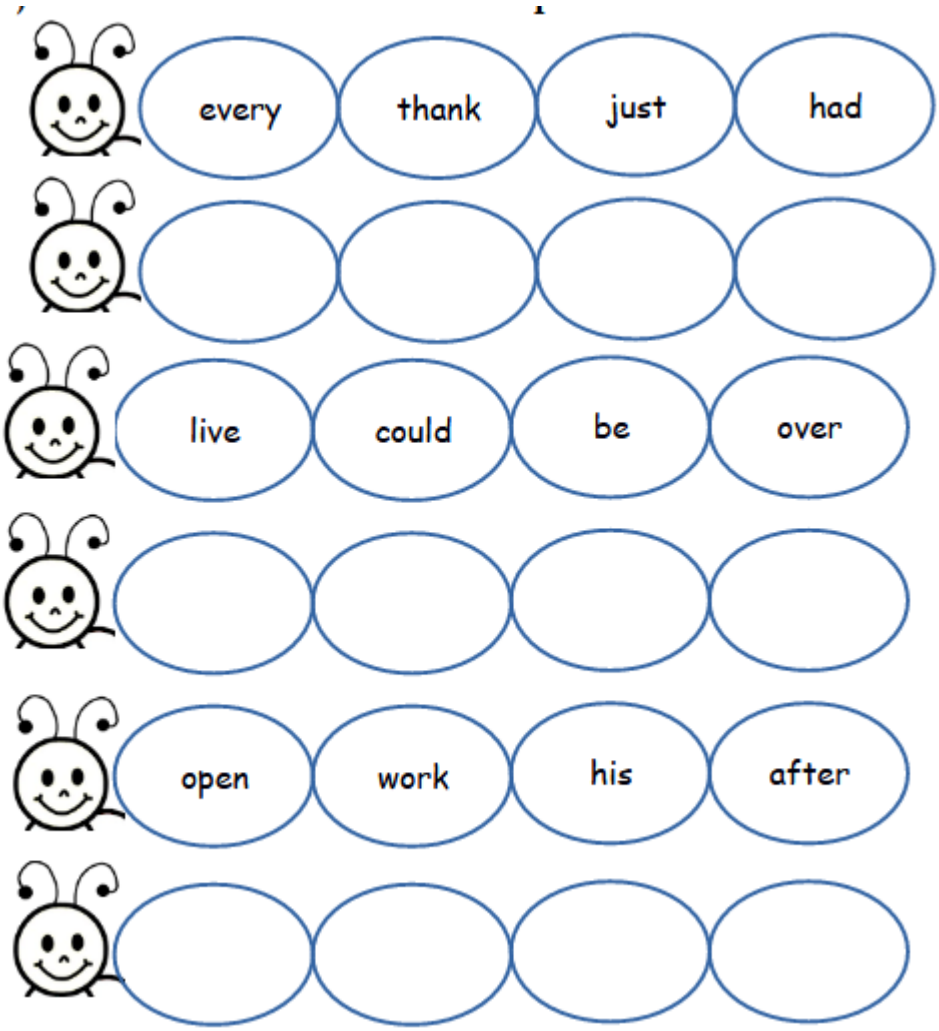

Look at the words on each caterpillar. Write the words in alphabetical order

Q.2) Rearrange the words to form meaningful sentences :

1) is / my / name / John .

_____

2) in / she / the / park / likes / to / walk .

_____

3) English / I learning am.

_____

4) always / late / he / is / for / class .

_____

5) ice-cream / I / love / eating .

_____

Q.3)

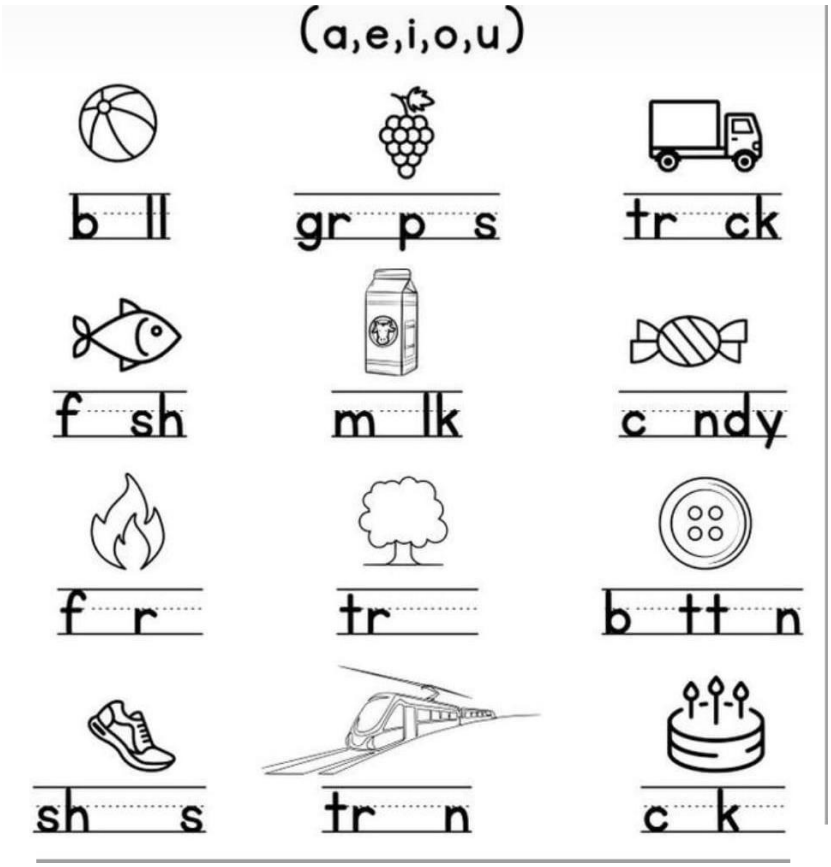

Write the missing vowels in the given blank :

Q.4) Rewrite each sentence correctly. Begin each sentence with capital letter and add the correct ending punctuation :

1) this is my garden bag

_____

2) it makes planting fun

_____

3) my garden gloves are in it

_____

4) i like my garden bag

_____

****

SUBJECT - ENGLISH LITERATURE

Note: Read Chapter 1 'Holiday Oh ! No ! No !' and Chapter 4 'The Magic Stick'

Q.1) Answer in one word:

1) Name of the baby elephant : _____

2) A magic stick : _____

3) It wanted to go on a holiday : _____

4) Their children were hungry : _____

Q.2) Complete the lines:

1) He puts his _____ trunk inside and takes the _____.He puts the pencil in his _____ and tastes it.

2) Birds are flying to collect food for their _____, Suddenly it becomes _____ and they cannot see _____.

Q.3) Read Chapter 9 from your English Literature Book and draw or paste the picture of any one character and write 5 to 6 lines about it.

Q.4) Make 5 flash cards of any 5 animals and write a five lines about them on the flash card itself.

******

SUBJECT: MATHEMATICS

Note : Learn tables from 2 to 10

Q.1) Complete the following questions from the given hints :

162	**328**	**273**	**184**
680	**204**	**127**	**95**
755	**827**	**951**	**616**

In the table, Can you find ?

A number between 100 and 150	
A number between 900 and 1000	
A number smaller than 100	
A number between 300 and 400	
A number that has 6 tens	
A number that has 5 ones	
A number that has 6 hundreds.	
A number that has 2 digits the same.	
A number with no tens	

Q.2) Write the smallest and greatest number in each set and arrange them in ascending order:-

	Smallest	Greatest	Ascending order
1,3,5,4			
3,0,7,2			
9,8,5,1			
6,7,4,0			
5,9,2,1			
3,6,10,8			

Q.3) Fill in the blanks with the correct sign <,> or =

(a) 116 ____ 142 (b) 233 ____ 147

(c) 203 ____ 349 (d) 382 ____ 209

(e) 232 ____ 109 (f) 159 _____ 240

(h) 304 ____ 310 (I) 110 ____ 101

Q.4)

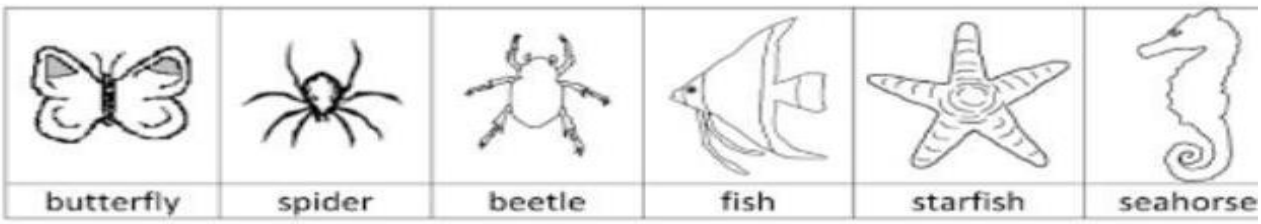

Write the correct ordinal number for the position of the pictures :

1. If the butterfly is the first animal, then :
2. Which animal is fourth ? _____
3. What place is the starfish in ? _____
4. What place is the spider in ? _____
5. Which animal is third ? _____
6. Which animal is last ? _____
7. Colour the second animal red.
8. Colour the fourth animal orange.
9. Colour the first animal yellow.
10. Colour the third animal black.
11. Colour the 6th animal green.

Q.5) Write the place value of the underlined digit of the given numbers:

1<u>5</u>4	50	44<u>7</u>	7	<u>8</u>43	800
34<u>5</u>	_____	<u>8</u>94	_____	3<u>3</u>4	_____
6<u>7</u>4	_____	<u>2</u>53	_____	4<u>4</u>6	_____
45<u>1</u>	_____	<u>3</u>76	_____	<u>6</u>25	_____
8<u>5</u>5	_____	54<u>2</u>	_____	<u>1</u>68	_____
<u>3</u>69	_____	1<u>6</u>4	_____	73<u>8</u>	_____
<u>4</u>09	_____	38<u>9</u>	_____	7<u>9</u>9	_____
7<u>0</u>7	_____	<u>3</u>28	_____	8<u>4</u>8	_____

Activity : Family Birthdays :

Record the birthdays of your family members in the table provided. The birthday should be in ascending order of age (youngest members of the family to the eldest member of the family.) Also paste pictures of your family members. Attach the sheet with your Holiday Homework.

Name	**Relation**	**Date of Birth**

*****

COMPUTER SCIENCE

Read Chapter 1 'Know your Computer' and then answer the following questions:

Q.1. Choose the correct answer:

1. Which of the following is true about a computer ?
    1. A computer can run. _____
    2. A computer can sing. _____
    3. A computer can eat. _____
    4. We can type on a computer. _____
2. The full form of PC is :
    (a) Process Computer _____ (b) Private Computer _____
    (c) Personal Computer _____ (d) Perfect Computer _____

Q.2. Write whether the following sentences are 'True' or 'False':

1. A desktop computer needs a battery. _____
2. A computer can be used to design clothes. _____
3. A computer can take its own decision. _____
4. Computers are used in banks to keep records of the customers and their accounts. _____

Q.3. Answer in one word:

1. A computer can store a large amount of …….
2. A computer can be used to book ……
3. We can use a computer to draw ……..
4. ……. are smaller than desktop computers but larger than tablets.

Q.4.

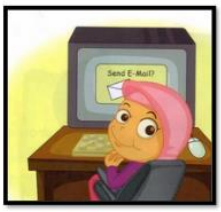

Look at the pictures and write what are they doing on a computer ?

1. …….

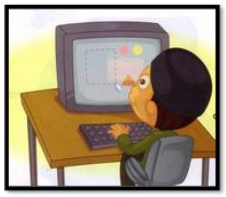

2. ……

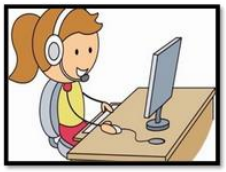

3. …….

Q.5) Write two uses of computer at school.

_____

_____

Q.6) Write two places where you have seen a computer.

_____

_____

***

SUBJECT: E.V.S

Note : Read chapters 1 and 2

Q.1) Fill in the blanks with the help of the picture clues :

1) We use _____ 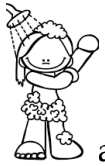 and _____ 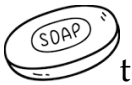

to keep our body clean.

2) We use _____ 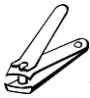 to cut short our nails.

3) We use _____ to 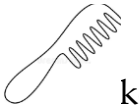 keep our hair tidy.

4) We use a _____ 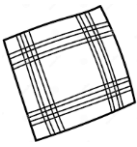 to blow our nose .

Q.2) Write the names of any 5 internal organs and 5 external organs :

	Internal Organs	External Organs
1.		
2.		
3.		
4.		
5.		

Q.3) Complete the spellings and draw the picture of the sense organs:

E __ R __	E __ E __	S __ __ N	T __ __ G __ E	N __ S __

****