SAINT JOHN'S ACADEMY, PRAYAGRAJ

CLASS:PREP SEC……. ENGLISH HOLIDAY HOMEWORK DATE:….. ……

NAME_____ ROLL NO._____ ADM.CODE_____

1)

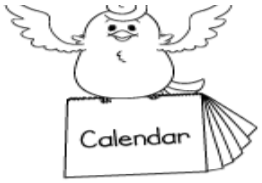

Trace the names of the week and write it in order:-

Beginning of the Week

Friday

Sunday

Wednesday

Tuesday

Saturday

Thursday

Monday

2) Write the Action words:-

1. 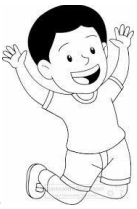 _____

2. 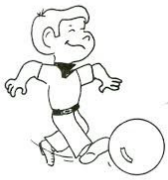 _____

3. 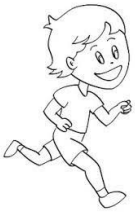 _____

4. 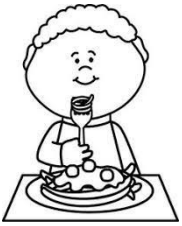 _____

3) Rearrange the following jumbled words:-

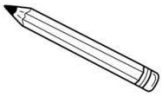

1.cipeln _____

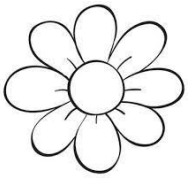

2.weflor _____

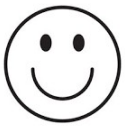

3.apyhp _____

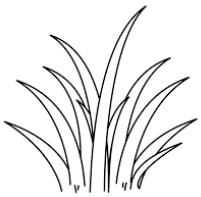

4.rasgs _____

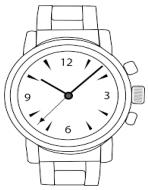

5. cthwa _____

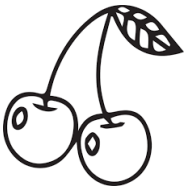

6. eryrhc _____

4) Name the following pictures:-

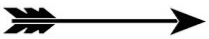

1. _____

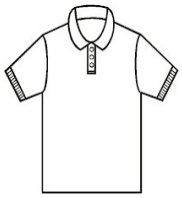

2. _____

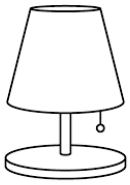

3. _____

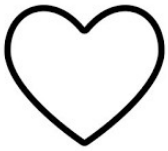

4. _____

***

E.V.S

1)

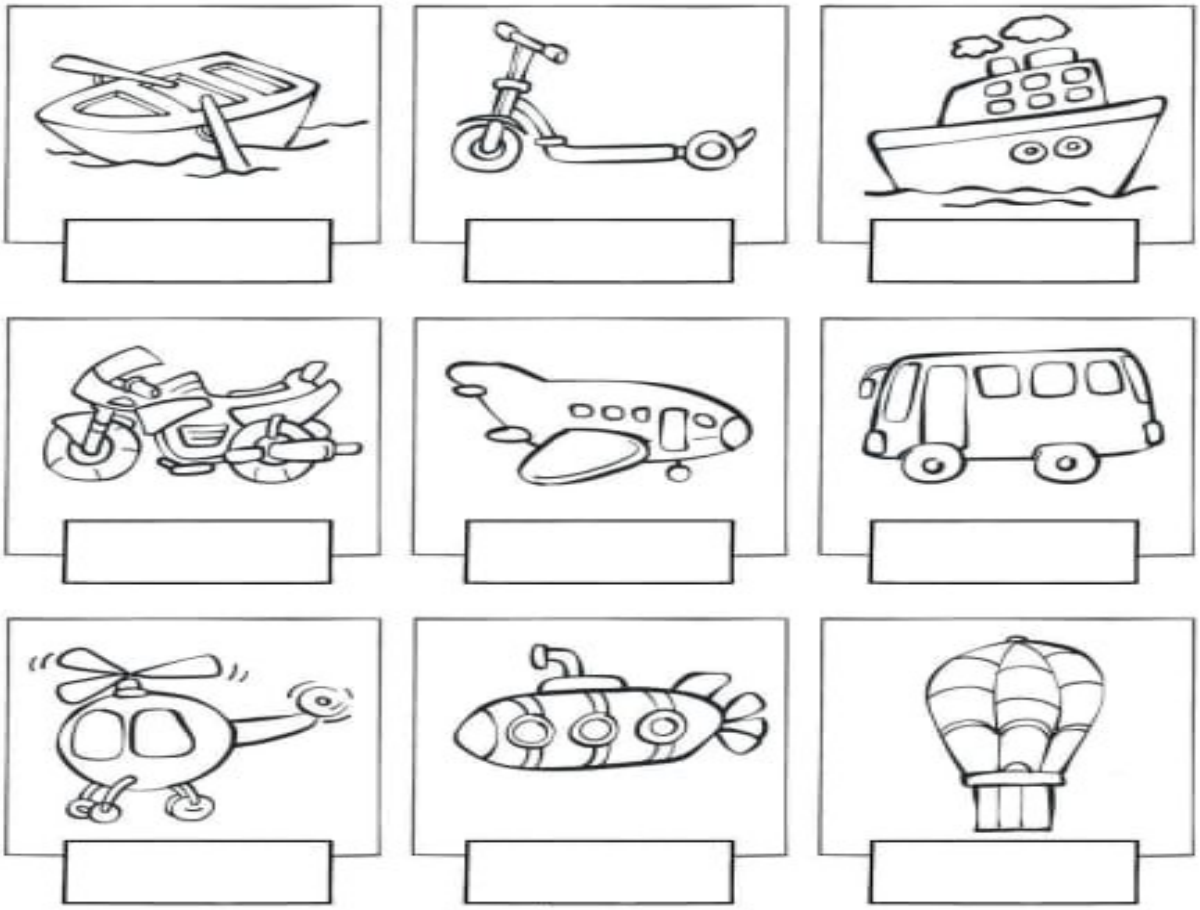

Write 'Air', 'Water' and 'Land' Transport in the box below:-

2) Colour the picture to show what the plants need to grow :-

a.

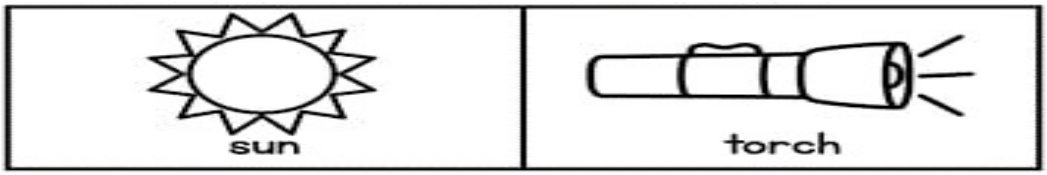

b.

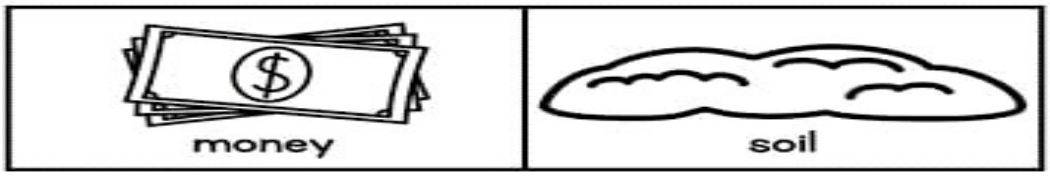

c.

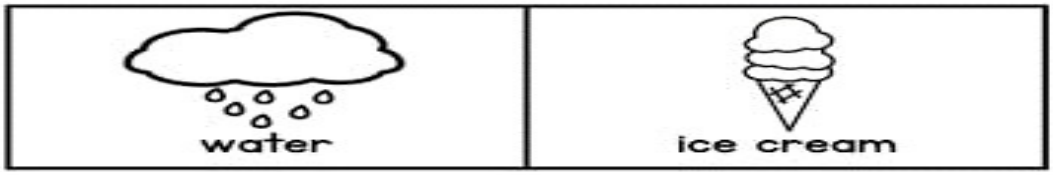

d.

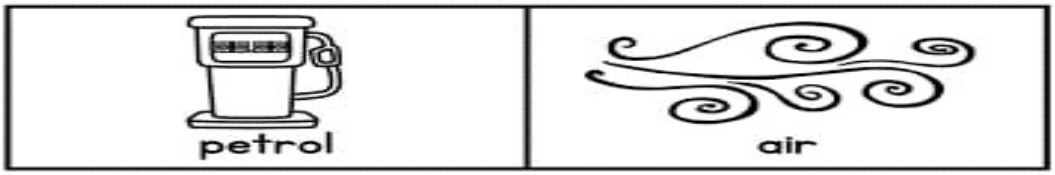

3)

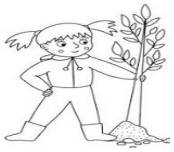

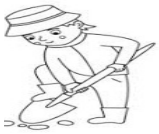

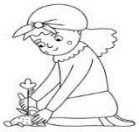

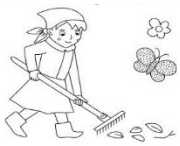

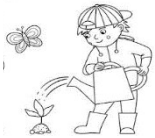

Write numbers from 1-5 in the box according to the correct sequence:-

4)

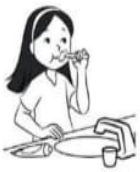

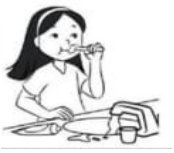

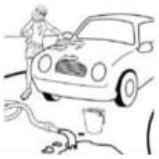

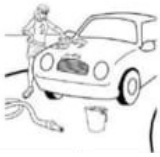

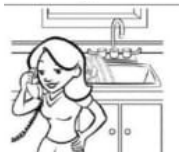

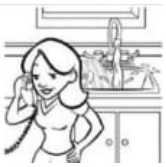

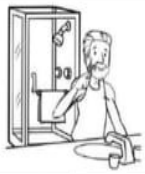

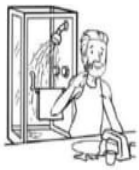

Tick ( ) the picture that shows saving of water and the Cross (X) the picture that shows wastage of water:-

5)

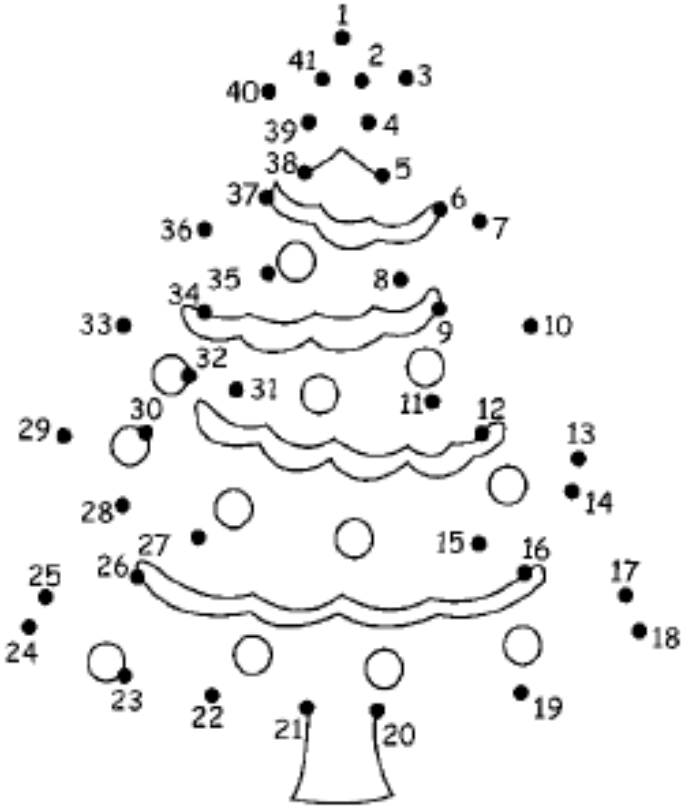

Join the dots and colour the picture:-

MATHS

1) Arrange the numbers in descending order :-

15	14	16	13	19
10	22	92	13	30

2)

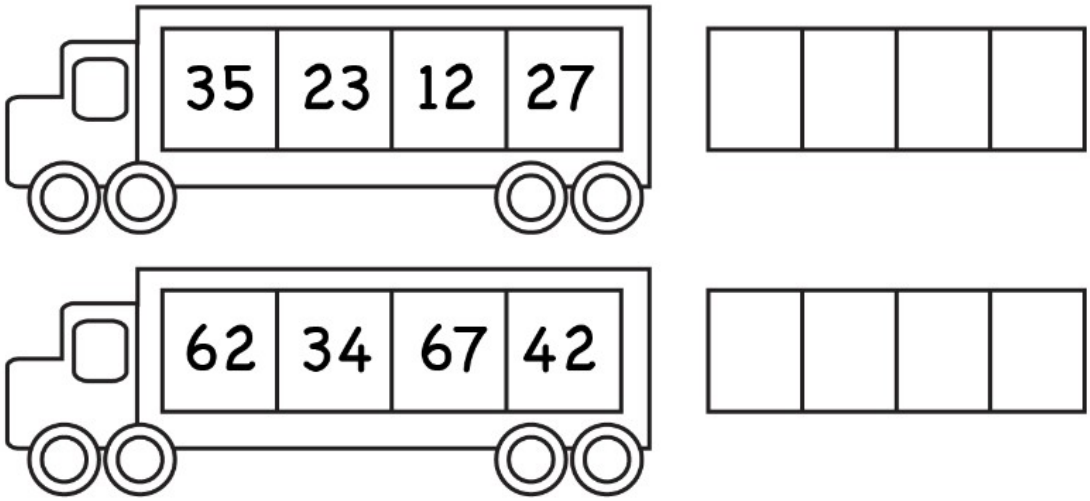

Arrange the numbers in ascending order :

3)

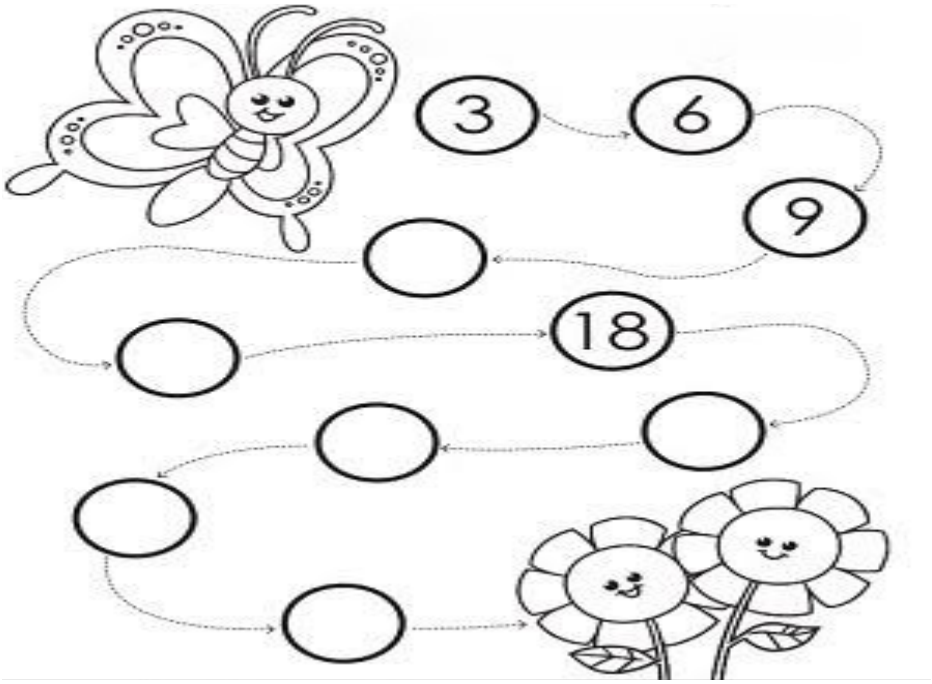

Count by 3's and fill in the missing numbers:-

4)

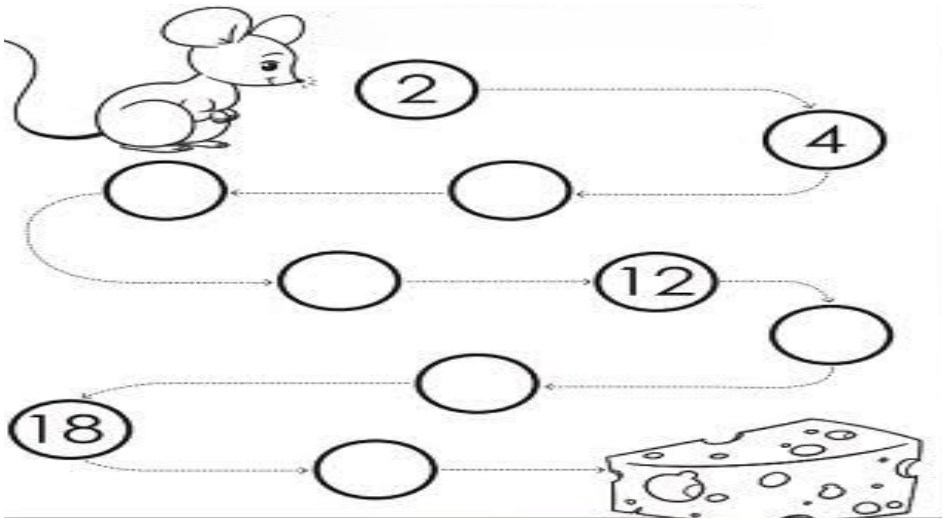

Count in 2's and fill in the missing numbers:-

5)

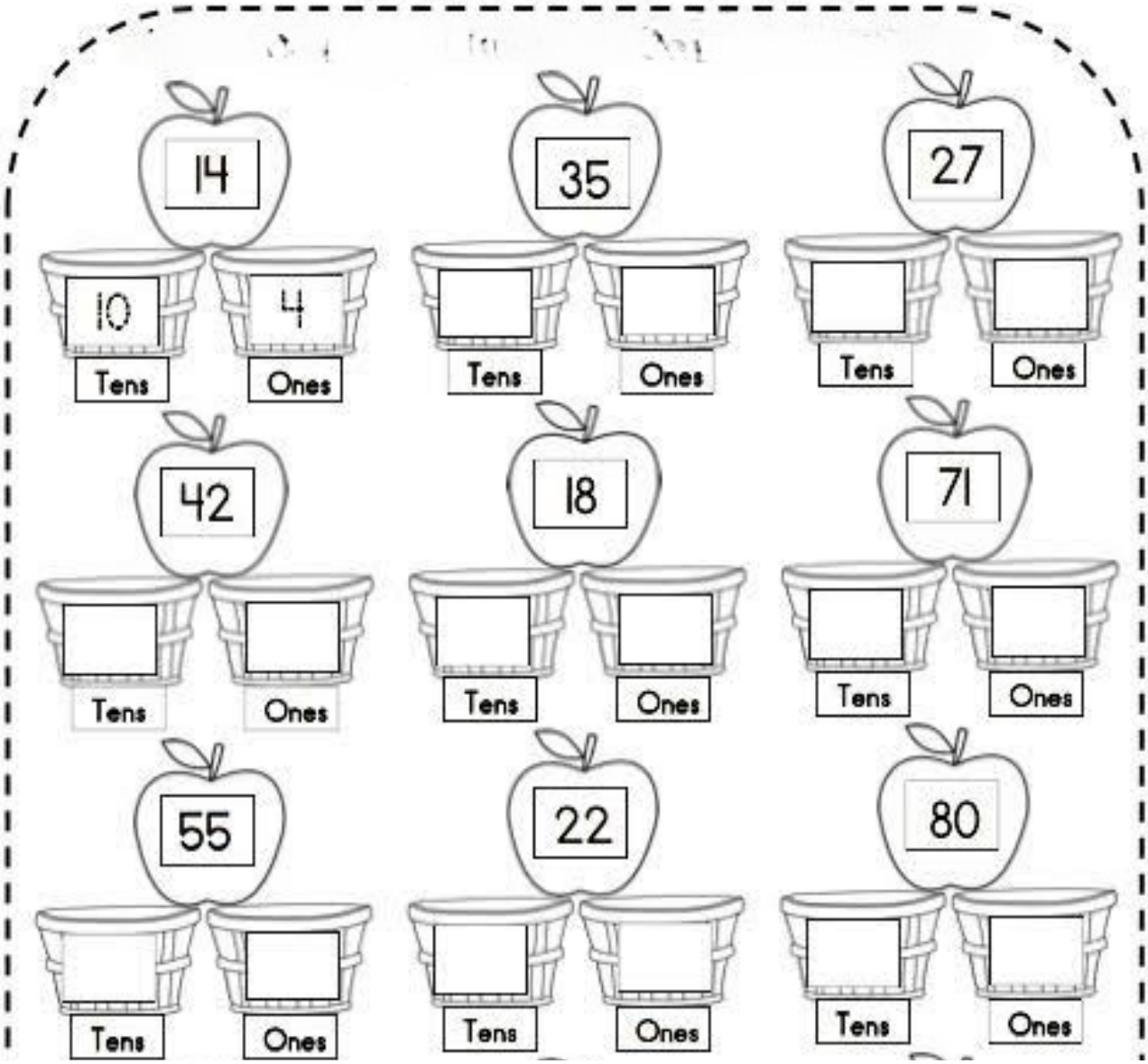

Write Tens and Ones:-