SAINT JOHN'S ACADEMY, ALLAHABAD
CLASS I SEC. _____ WINTER HOLIDAY HOMEWORK 2023-24

Name : _____ Adm Code. _____

[Note : The winter holiday homework is to be done on these sheets only and submitted to the subject teachers on the first day when the School reopens.]

ENGLISH LANGUAGE

Q.1. Where is the dog ? Fill in the blanks with the Preposition below :

under , on , beside , behind , in front of , in

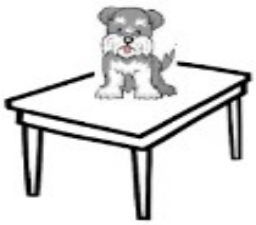 The dog is _____ the table.	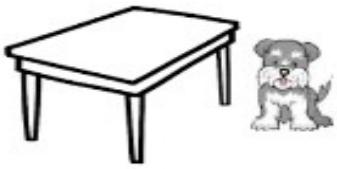 The dog is _____ the table.	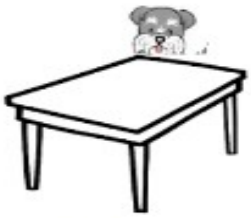 The dog is _____ the table.
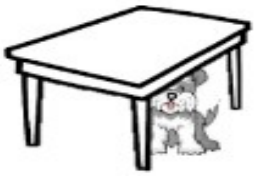 The dog is _____ the table.	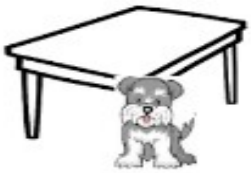 The dog is _____ the table.	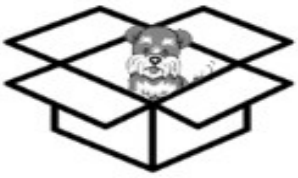 The dog is _____ the box.

2.Creative Writing: Draw and colour a train and write 3 lines on it :

1)_____

2)_____

3)_____

2.Fill in the blanks using helping verbs (is / am / are) :

a) I _____ thirsty

b) They _____ playing.

c) She _____singing.

d) We _____dancing.

e) It _____ raining heavily.

SUBJECT – ENGLISH LITERATURE

[Note:Read chapter 11 and 13 and write 10 difficult spellings from both the chapters. Learn the poem The Little Poem]

1.What sounds do these things make ? Take help from the words given in the box:

Rings	**Chugs.**	**Ticks**	**Jingle**

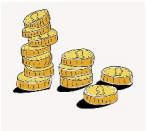			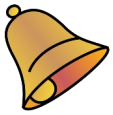	
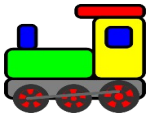			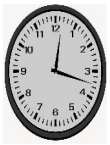	

2.Fill in the blanks with the correct answer :

a) The _____ was shining brightly.

b) The lake was_____.

c) All the animals were _____.

3.Make sentences with the given words :

1) parrot _____

2) lollipop _____

END

SUBJECT – E. V. S

[Read chapters 'People, Places and Us' and 'Plants']

Name : _____ Adm Code. _____

1) Draw or paste the different parts of a plant in the given box
Note- (You can use coloured paper to show the different parts)

Stem

Flower

Leaves

Root

Fruit

2) Look at the pictures given below and write H for Healthy food and J for Junk food

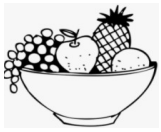

_____

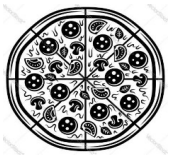

_____

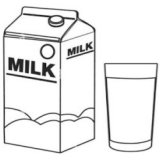

_____

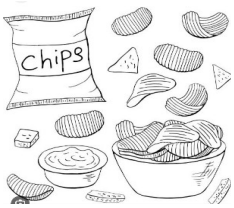

_____

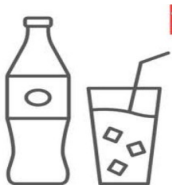

_____

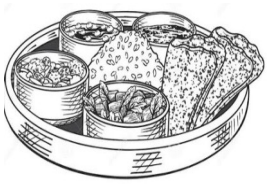

_____

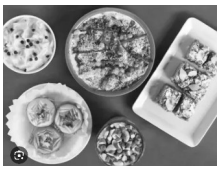

_____

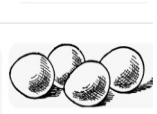

_____

3)

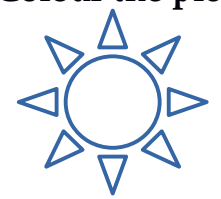

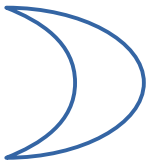

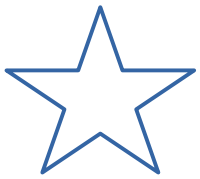

Colour the pictures given below and write two lines about them :

4) Make a model of A Traffic Light using a cardboard or shoebox and paste coloured paper showing different traffic lights. Write 4 lines about it.

E) Draw or paste any two objects that moves with the help of wind

END

SUBJECT – MATHEMATICS

Name : _____ Adm Code. _____

Q.1. Read and solve :

a) Jerry picked 7 apples. He ate 2 of them. How many does he have left ?

_____ apples.

b) 2 squirrels are black. 3 squirrels are gray. How many squirrels are there in all ?

_____squirrels.

b) There are 5 butterflies. 3 flew away. How many butterflies are left ?

_____ butterflies

Q. 2.

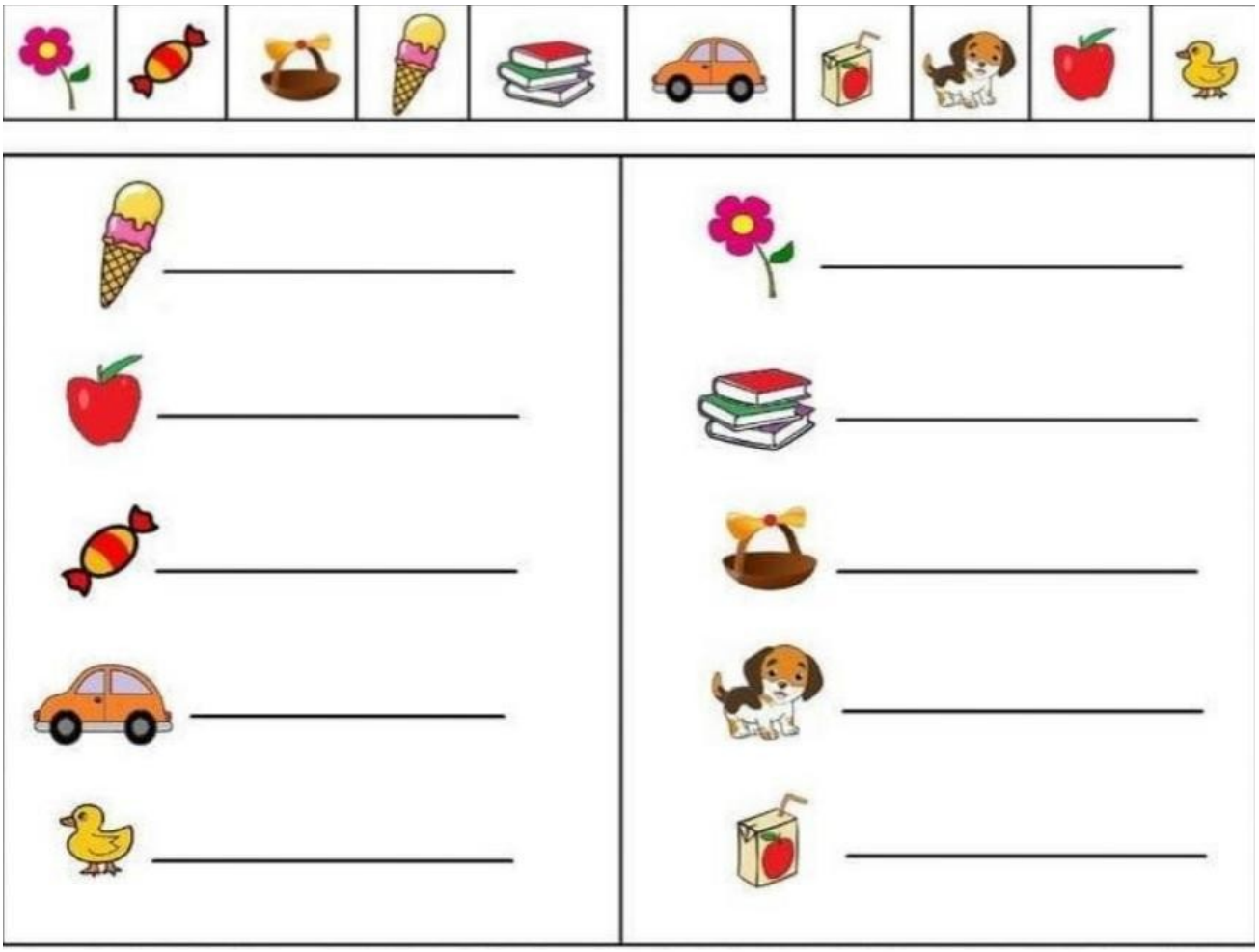

See the objects that given below and write down the position of an object in the way of expressing an ordinal numbers.

Q.3.

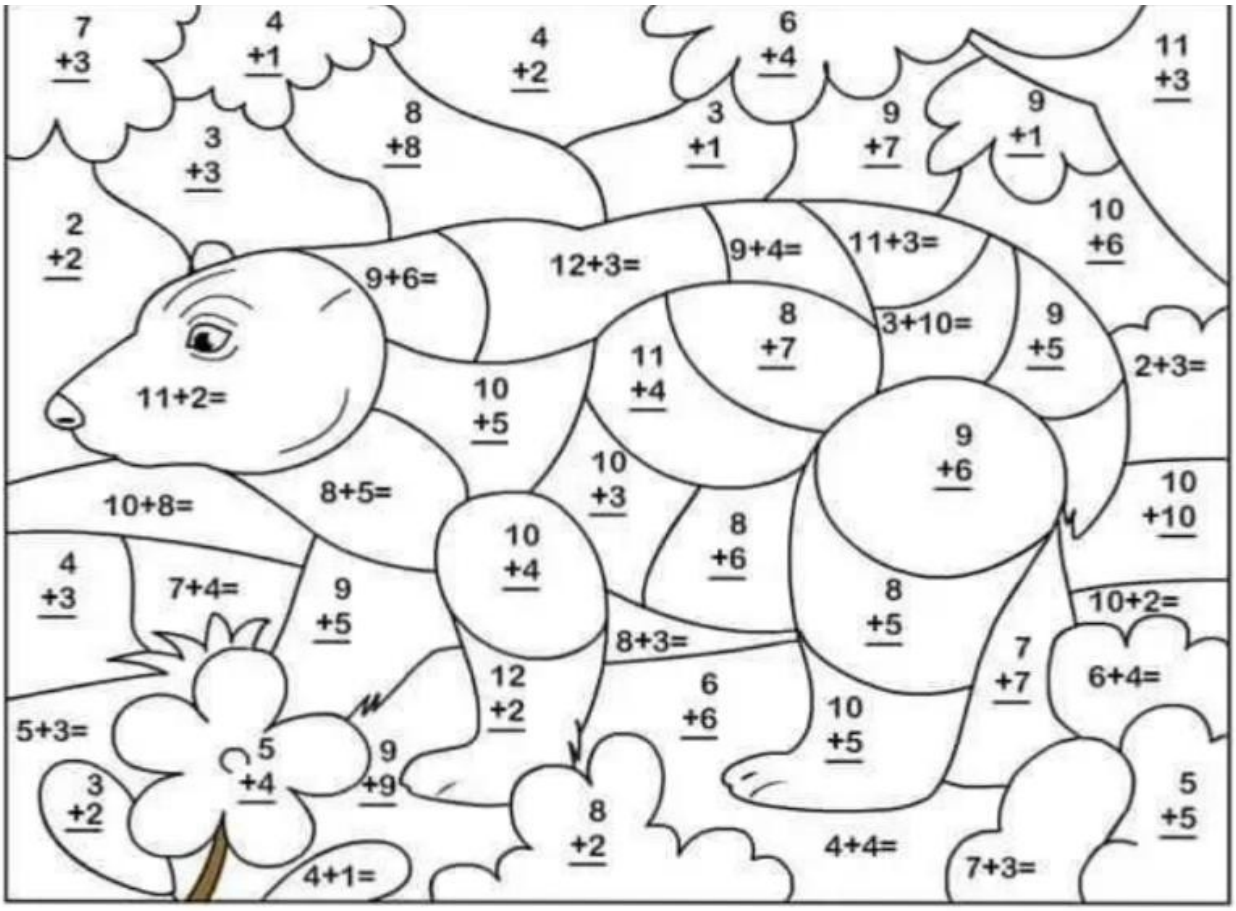

Add the given numbers and colour the picture :

green	5,10	yellow	8,12,18
pink	9	blue	4,6,16
gray	7,11,20	brown	13,15,14

Q.4. Solve.

79 25 38 89 59 82

0 5 16 42 92

Less than 50

More than 50

Q. 5. Activity: Make a wall clock using a cardboard and paper.

***

SUBJECT – COMPUTER SCIENCE

[Note : Read Ch.7 and 8 from your Computer Book and then answer the following]

Q.1) Name the following

1) I am used to keep food items and cold drinks : _____

2) I am a rectangular box where you keep pencils erasers and colours : _____

3) I hang on my shoulders and keep my books in it : _____

Q.2)

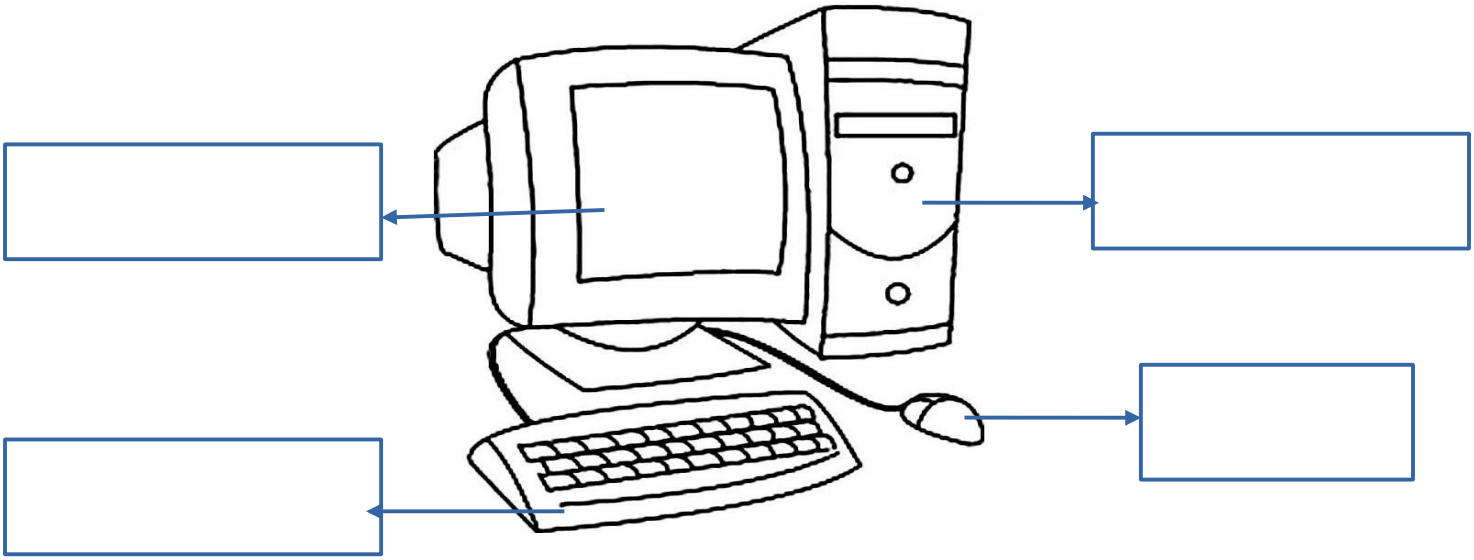

Colour the picture and name the parts of a computer :

Q.3) Match the Tux paint tool icons with their name

1.	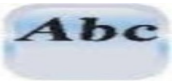	Lines tool	
2.	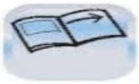	Text tool	
3.	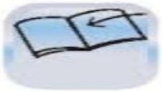	Eraser tool	
4.	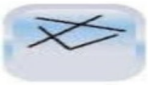	Save tool	
5.	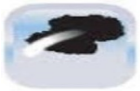	Paint tool	
6.	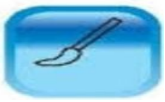	Open tool	

Q.4) Paste the pictures of two Storage device in a computer

***