SAINT JOHN'S ACADEMY, ALLAHABAD
CLASS II SUMMER RECAPUTILATION SHEET
ENGLISH LANGUAGE

Name : _____ **Adm Code.** _____

1) Rewrite the words in alphabetical order.
green, brown, purple, yellow.

_____

lion, giraffe, alligator, donkey.

_____

2) Rearrange the word to create sentences. Remember the punctuation
pilot the aeroplane flies an.

_____

policeman the caught thief the.

_____

3) Fill in the blanks with Nouns:

1. Peter has a red _____.
2. The _____ rises in the east.
3. _____ is a big city.
4. _____ was a milkmaid.
5. _____ made us.
6. I go to _____ on time.

4) Make sentences:

1) flung - _____

2) climbed - _____

3) eating - _____

4) funny - _____

5) Answer the questions:

Q.1) Where did the monkey climb to eat the banana ?

Ans : _____

_____

P.T.O

Q.2) What did Johnny do while eating the banana ?

Ans : _____

_____

Read the passage and tick the correct answer of the following questions.

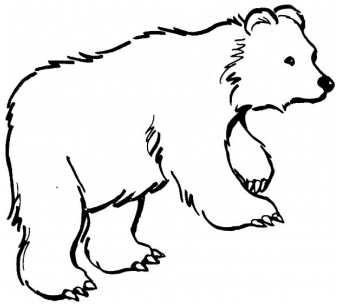

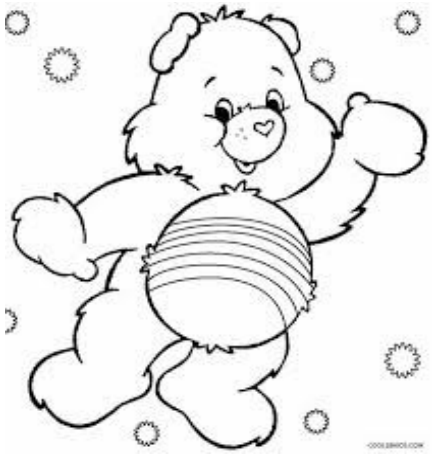

Bears are very large animals and are found all over the world. There are seven different species of bears. Some species of bears are great swimmers. The brown bear is the biggest bear in the world.

1) How many species of bears are there?
   a. Seven b. Eight c. Nine
2) Which is the biggest bear in the world?
   a. Brown bear b. Polar bear c. Panda
3) The bear are great:
   a. Dancers b. Swimmers c. Runners

*_*_*

SOCIAL STUDIES

1 Fill in the blanks:-

a. We should eat with _____ hands.

b. We have _____ meals everyday.

c. Dirty water can make us _____.

d. Water falls on the earth as _____.

e. Clothes protect us from heat, cold and _____.

f. Vegetables such as _____ and _____ can be eaten raw.

g. We need food when we are _____.

2 Match the following: -

a. Brush your teeth	precious	
b. Water is	twice a day	
c. We get wool from	cool	
d. Cotton clothes keep us	sheep	

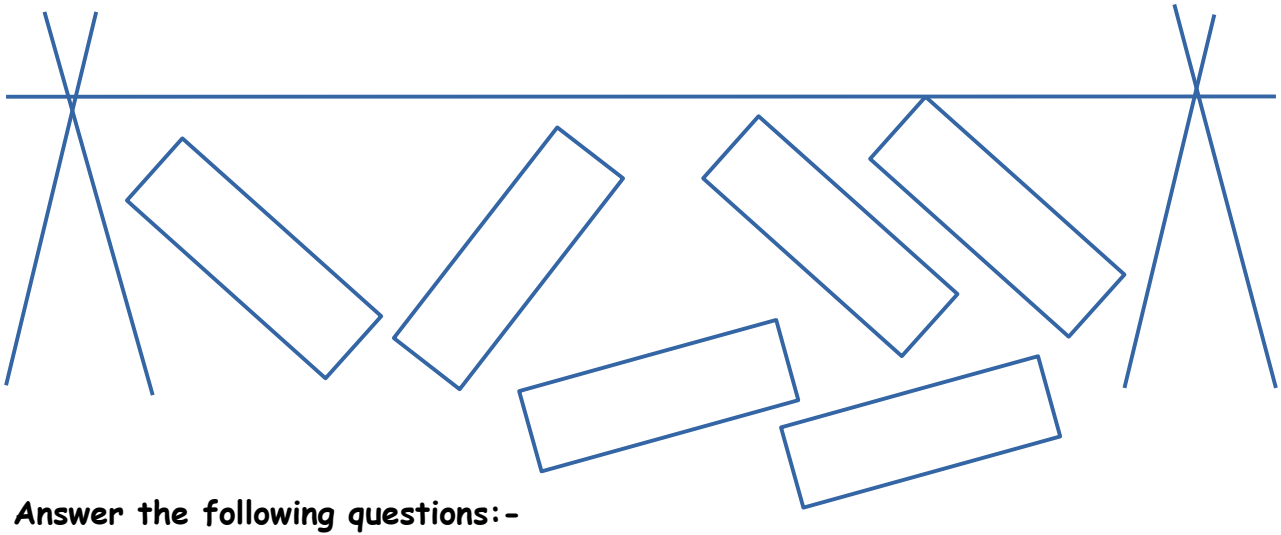

3 A strong wind blew away the clothes hung on this clothes-line. Fill in the missing letters to find out their names.

4 Answer the following questions:-

Q.1) Write any two uses of water.

Ans: _____ _____

Q.2) You are at a sea beach. Mummy does not let you drink water from the sea. Why?

Ans. Mummy does not let me drink water from the sea because it is _____.

p.t.o

Q.3) Name any two sources of water. Also draw their picture :

Ans: _____ _____

4. Write the correct answer:-

a. Many rivers flow in to a _____.

b. Many streams join to form a _____.

c. Students wear a _____ in School.

d. _____ is made from cotton balls.

--*

SCIENCE

Fill in the blanks

1) A _____ tree gives us fruit.

2) The _____ grows below the ground

3) Plants grow from _____.

4) Our body is covered by _____.

5) The upper arm of the leg is called_____.

2)

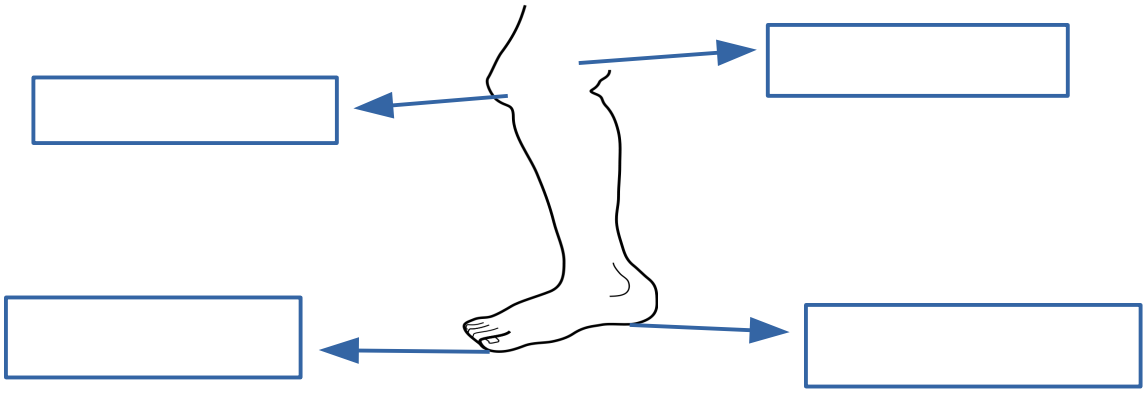

Label the following parts of a leg

3)

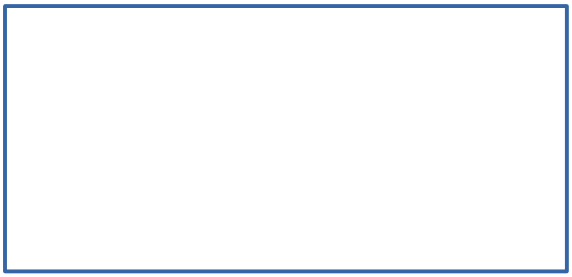

Stick the leaf of a shrub here.

Q.1) What is this shrub called ?

Ans: _____

Q.2) What colour flower does it have ?

Ans: _____

Q.3) When do the flowers bloom ?

Ans: _____

4) Give one word answer:

a. What are the arms and legs called ? _____.

b. What is fixed at the bottom of the mouth ? _____.

c. Name the teeth which appear when we are small. _____.

d. What is the stem of a tree called ? _____.

e. It has weak stems : _____

Draw any two sense organs and write it use:

Use : _____

Use : _____

*_*_*

CLASS II SEC ..... COMPUTER SCIENCE SUMMER RECAPUTILATION SHEET

Name : _____ ADM. CODE. _____

1. Answer the following:-

a. Name any four places where computers are used :

_____ , _____ ,

_____ , _____ ,

b. Computers which are kept on a desk are called _____.

c. A printed copy on a paper is called _____.

d. Computers are used in shop for printing _____.

e. The brain of a computer is called _____.

2. The full form of the following:-

1) C PU : _____

2) C D : _____

3) Guess! Who am I ?

a. I have many keys. I am a _____.

b. I look like a T.V. I am a _____.

c. You use me to take printouts _____.

d. I am the brain of a computer. I am a _____.

e. I am used to record your voice. _____.

f. I am an electronic machine. _____.

4) State how is a computer used in different fields:-

a. At home : _____

b. In school : _____

5) Draw or paste and name any four parts of a computer also name them :

_____	_____	_____	_____

MATHS

1) Fill in the blanks :

1. Write in expanded form of 216 : _____
2. 76 + 23 = _____
3. Find the product of 7 X 5 = _____
4. 2 hundreds + 3 tens + 5 ones = _____
5. Write the number which comes after 186 : _____
6. 3 + 3 + 3 + 3 + 3 + 3 = _____ X 3
7. 2 less than 296 = _____
8. The number for months in a year : _____
9. 500 p + 500 p = Rs _____
10. The place value of 2 in 247 is _____ .

2) Solve the following :

T	O
9	8
2	5

	T	O
	6	3
+	2	4

3) Draw the hands to show the given time in the clock :

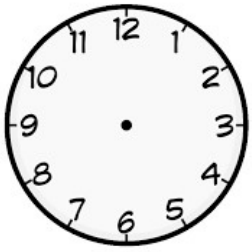

9 O'clock

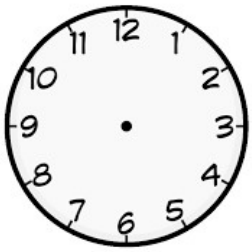

07:15

4) Complete as directed :

90	51	42	12

1) Colour odd numbers in red and even numbers in yellow.

2) Arrange in adcending order : 53 , 4 , 45 , 100

3) Encircle the biggest number and cross out the smallest number :

905 , 345 , 377 , 102

p.t.o

4) Fill in the missing numbers : 505 , _____ , _____ , _____ . _____ , 510

5) What number does the abacus show. Write in the box. Also write in words :

In words _____ .

In words _____ .

-- END -*-*